Transport Counting Worksheet

Date_____ Name_____

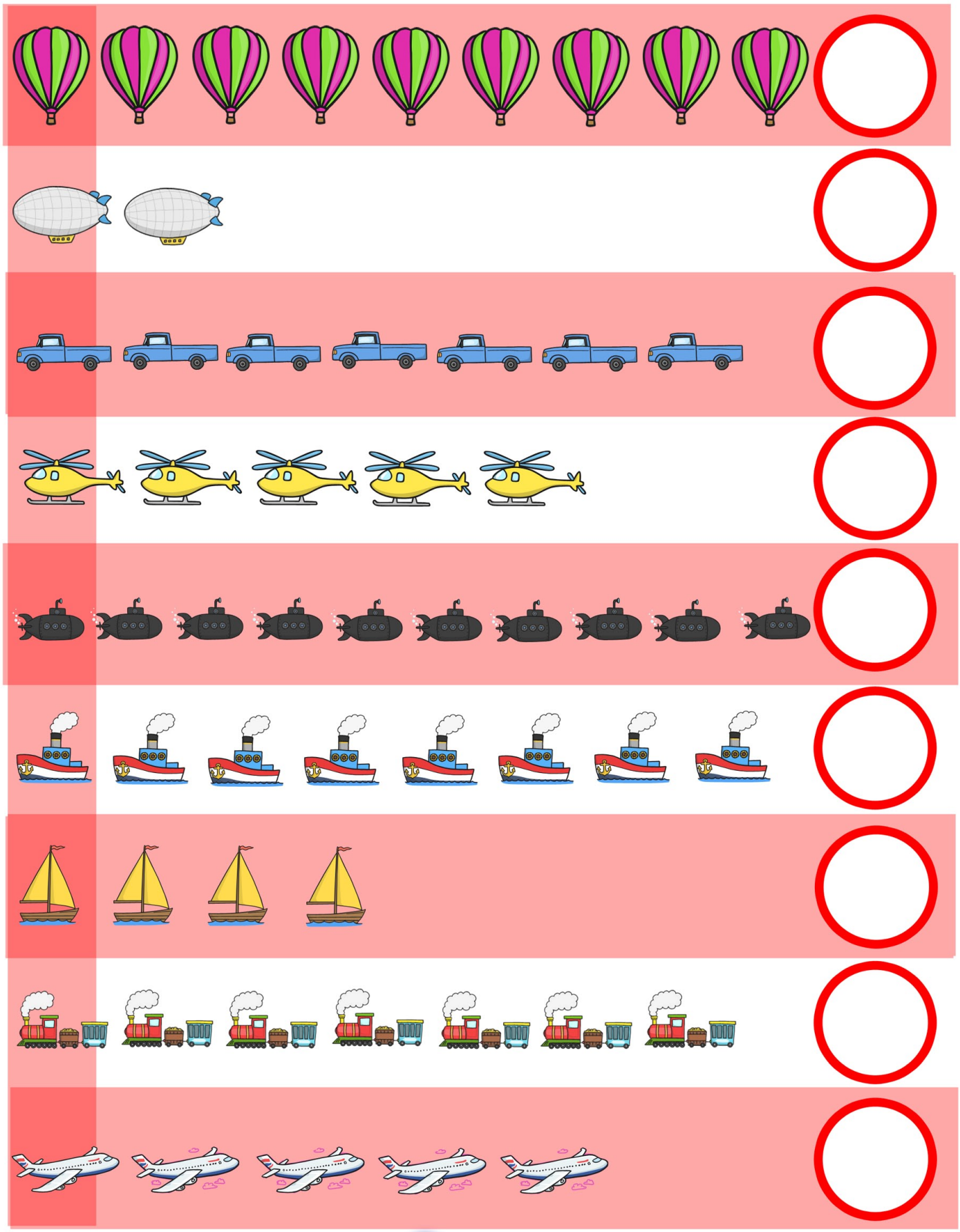

Write your answers in the circles.

twinkl www.twinkl.co.uk
Copyright © Twinkl Ltd

Transport Addition Sheet

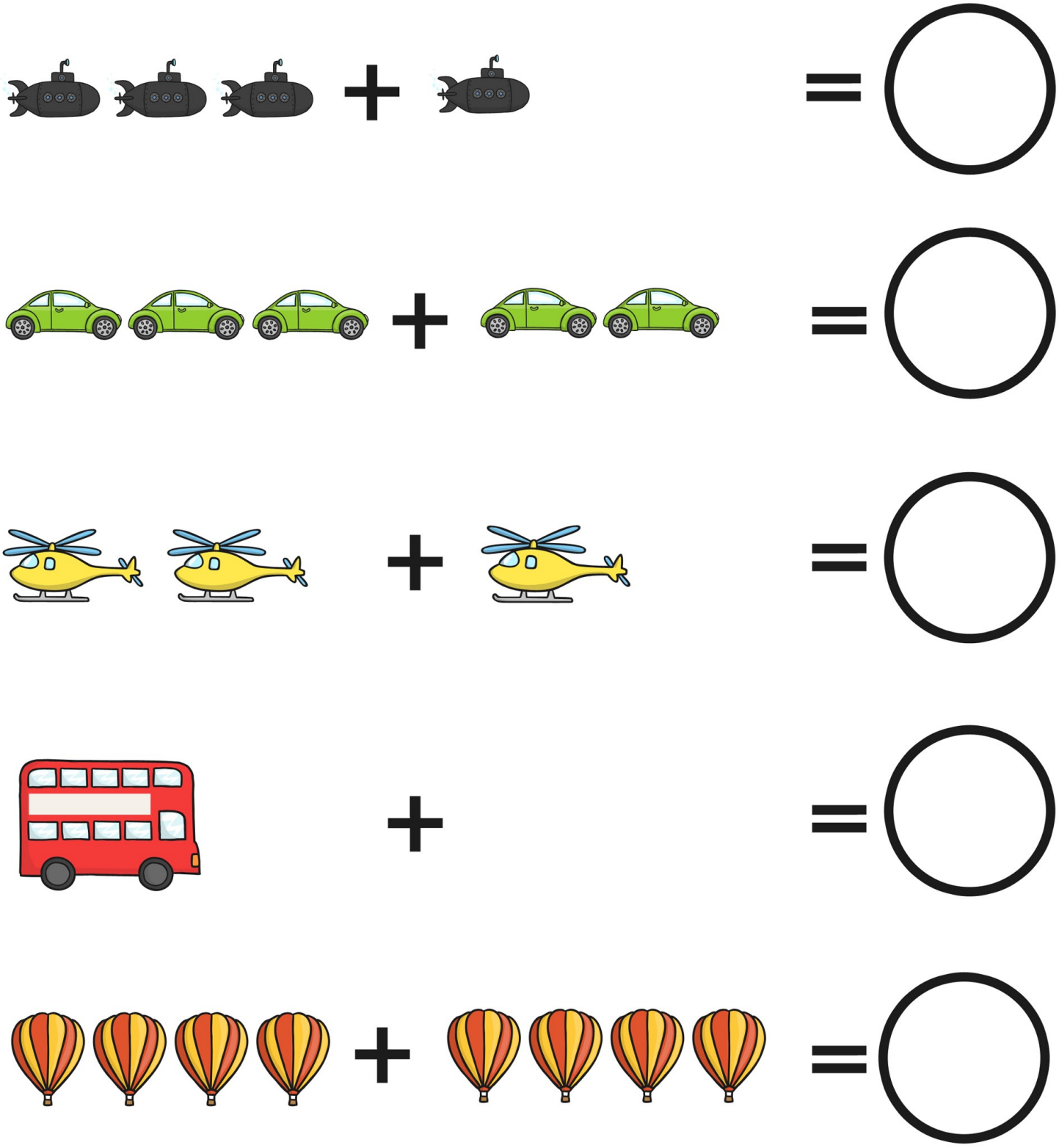

Write the answers in the circles.