BRICKWORK Mathematics

Prior Learning Assessment
Division Year 5

Multiplication + Division

1) Answer these division sums

a) 45 ÷ 9 =

b) 96 ÷ 8 =

c) 270 ÷ 3 =

d) 3600 ÷ 6 =

e) 420 ÷ 70=

2) Answer these division sums

a) 86 ÷ 2 =

b) 700 ÷ 2 =

c) 260 ÷ 4 =

d) 640 ÷ 4 =

e) 1000 ÷ 4 =

3) 848 ÷ 4 =

4) 654 ÷ 6 =

5) 6936 ÷ 3 =

6)

a)

5 | 3 4 2

b)

6 | 8 7 9 2

7) = 3920 ÷ 7

8) Write all prime numbers between 10 and 20.

_____

9) Circle all the numbers that are prime numbers.

21 29 45 37 13 12 43

10)

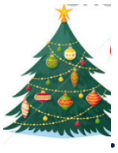

Mr and Mrs Roberts have 4 children. In each month of March, August and November they save £356 pounds to buy Christmas presents for their children. How much money do they have to spend on each child?

£

11) There are 340 children going on a school trip to the zoo. The children need to be organised so that there are 7 children in a group with 1 adult. How many adults will be needed on the trip?

adults

© Copyright 2018 Brickwork Mathematics

Multiplication + Division