BRICKWORK mathematics

Post Learning Assessment
Multiplication Year 5

Multiplication + Division

1) Answer these multiplication sums:

a) 27 x 4 =

b) 4 x 180 =

c) 30 x 8 =

d) 80 x 7 =

e) 9 x 300 =

2) ☐ = 199 x 7

3) 89 x 6 =

4) 745 x 8 =

5) 6750 x 3 =

6) 27 x 18 =

7) 543 x 14 =

8) 6520 x 21 =

9) Circle the numbers which are **not factors of 48**

7 1 16 8 4 3 14 9

10) Use the following numbers to complete this statement

3 9 6 2

☐ and ☐ are both factors of ☐☐

11)

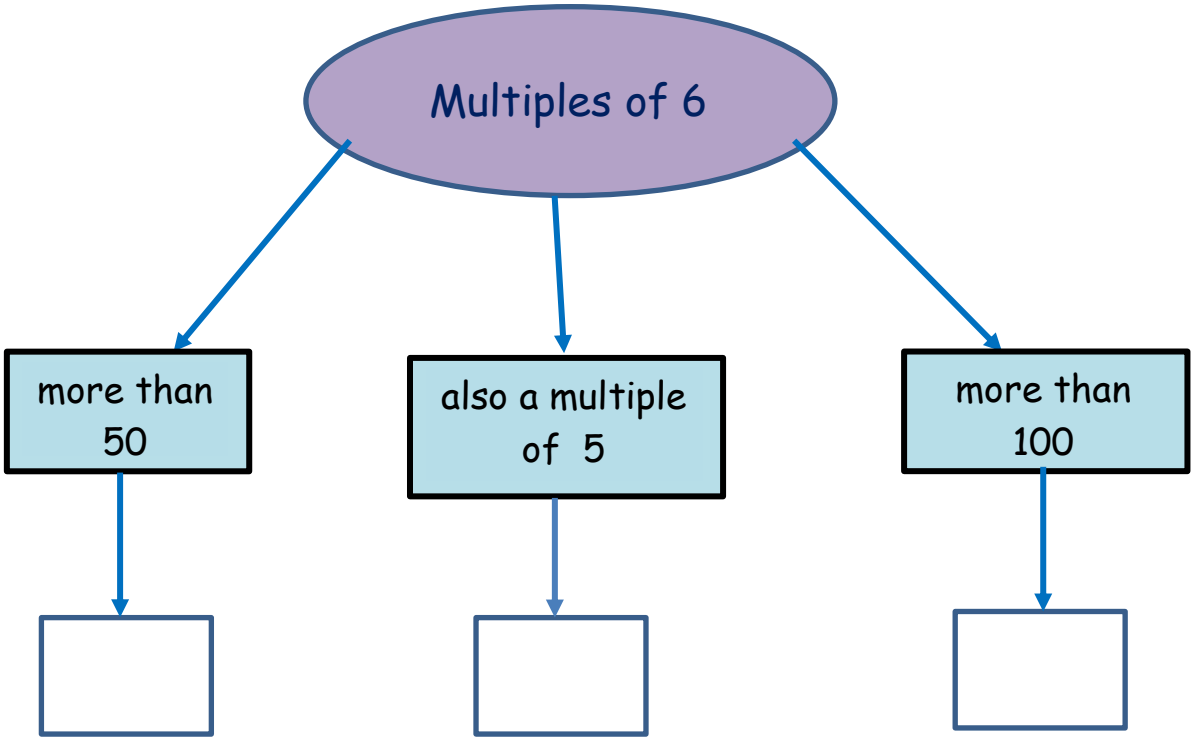

Complete the diagram:

12) Find the answer to the following question:

$8^2 = \square$

13) Place the correct symbol in the box:

$>$ $=$ $<$

$4^3 \quad \square \quad 9^2$

14) A car show room sells 6 identical cars in one month. They are priced at £8975 each. How many much money will the receive after 2 months?

£

15)

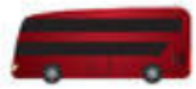

Key stage 2 plan a trip to an activity centre for the day. They order 5 double decker buses to take all of the children. Each bus holds 73 people. 46 members of staff are required to go on the trip. How many children will the buses hold?

people

BRICKWORK mathematics

© Copyright 2018 Brickwork Mathematics

Multiplication + Division